Functional Skills Maths & English

Past Papers I Model Answers I YouTube Videos

Centre-based Exams	Online Exams
Functional Skills Maths Level 2 Exam	Functional Skills Maths Level 2 Exam
Functional Skills English Level 2 Exam	Functional Skills English Level 2 Exam

Online Courses

Initial Assessment & Diagnostics to identify your level.
Interactive Self-learning course covering Entry Level, Level 1 and 2.
Skills Checks at the end of each course to test your knowledge.
Interactive Revision Scenarios to prepare you for the exams.

Maths I **English**

intechcentre

362 Essex Road, Islington, London N1 3PD
020 7354 5655
www.intechcentre.com

SAMPLE PAPER 1
Level 2 Functional Skills Mathematics

Duration: 25 minutes
Total marks: 15

SECTION 1 – CALCULATOR NOT PERMITTED
VERSION 1.0

Candidate name (first, last)

First

Last

Candidate enrolment number

Date of birth (DDMMYYYY)

Assessment date (DDMMYYYY)

Centre number

Candidate signature and declaration*

***I declare that I had no prior knowledge of the questions in this assessment and that I will not share information about the questions.**

You should have the following for this assessment:

- a pen with black or blue ink
- a pencil (for diagrams, graphs and charts only)
- an eraser
- a 30cm ruler.

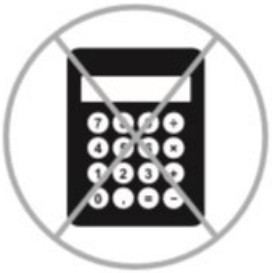

You must NOT use a protractor.
You must NOT use a calculator for Section 1.

General instructions

- Read through each question carefully.
- Write all your answers in this booklet.
- Check your calculations and check that your answers make sense.

© The City and Guilds of London Institute 2018

SECTION 1 – CALCULATOR NOT PERMITTED

There are **15** marks available in this section.

You should check all your work as you go along.

You must **not** use a calculator in this section.

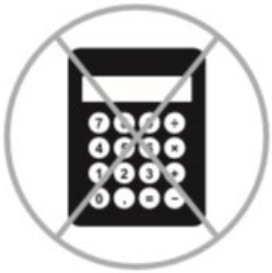

© The City and Guilds of London Institute 2019

Q1

What is $\frac{2}{3}$ as a percentage? Give your answer rounded to two decimal places.

$\frac{2}{3} = 0.6666...$

$66.6666...\%$

66.67%

66.67 %

(1 mark)

Q2

What is 14% of 200?

$1\% \times 14 = 14\%$ $10\% + 4\% = 14\%$

$\frac{1}{100} \times 200 = 2$

$2 \times 14 = 28$

28

(1 mark)

Q3

$2\frac{1}{2} + 3\frac{3}{4} =$

(*tick one box*)

$2 + 3 = 5$

A $5\frac{1}{4}$ ☐

B $5\frac{4}{6}$ ☐

C $6\frac{1}{4}$ ☑

D $6\frac{4}{6}$ ☐

$2 \times \frac{1}{2} + \frac{3}{4}$

$2 \times$

$\frac{2}{4} + \frac{3}{4} = \frac{5}{4} = 1\frac{1}{4}$

$5 + 1\frac{1}{4} = 6\frac{1}{4}$

(1 mark)

© The City and Guilds of London Institute 2019

Q4

What is 75 as a fraction of 125? Give your answer in its simplest form.

$$\frac{75 \div 5}{125 \div 5} = \frac{15 \div 5}{25 \div 5} = \frac{3}{5}$$

$\boxed{3}$

$\boxed{5}$

(1 mark)

Q5

$\frac{1}{2} - \frac{2}{7} =$

Give your answer in its simplest form.

$$\frac{7 \times 1}{7 \times 2} - \frac{2 \times 2}{7 \times 2}$$

$$\downarrow$$

$$\frac{7}{14} - \frac{4}{14} = \frac{3}{14}$$

$\boxed{3}$

$\boxed{14}$

(1 mark)

Q6

$(8 + 2 \times 6)^2 =$

BIDMAS

$8 + 2 \times 6 \Rightarrow 8 + 12 \Rightarrow 20$

$(20)^2 \Rightarrow 20^2$

400

(1 mark)

Q7

What is the value of $3ab$ when a = 5 and b = 6?

$3 \times a \times b \Rightarrow 3 \times 5 \times 6$

$3 \times 30 \Rightarrow 90$

90

(1 mark)

© The City and Guilds of London Institute 2019

Q8

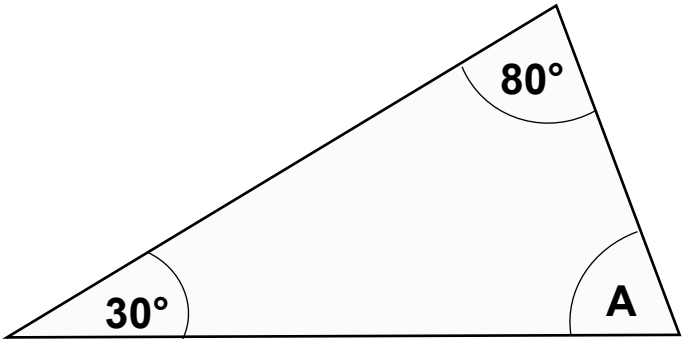

Calculate the size of angle A.

$30° + 80° + A = 180°$

$A = 180° - 80° - 30°$

$= 100° - 30°$

$= 70°$

70 °

(1 mark)

Q9

900 + 1500 ÷ 300 =

$900 + 5 = 905$

905

(1 mark)

Q10

147.206 – 95.438 =

$$\begin{array}{r} 147.206 \\ -\ 95.438 \\ \hline 51.768 \end{array}$$

51.768

(1 mark)

Q11 A car can travel 480 miles on a full tank of petrol. The tank holds 60 litres.
The fuel gauge shows there are 15 litres left in the tank.

How many more miles can the car travel before it runs out of petrol?

÷4 60 Litres : 480 miles ÷4
15 Litres : ? miles
120

120 **miles**

(1 mark)

© The City and Guilds of London Institute 2019

Q12

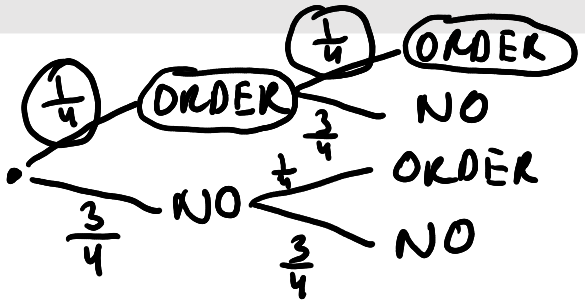

The probability that a salesperson will get an order from a visit to a customer is $\frac{1}{4}$

She has 2 visits tomorrow.

What is the probability that she will get orders from **both** visits tomorrow?

Give your answer as a fraction in its simplest form.

$\frac{1}{4} \times \frac{1}{4} = \frac{1}{16}$

$\frac{1}{16}$

(1 mark)

Q13 This table shows the change in the number of employees in different departments of a company compared to last year.

Department	Change compared to last year
Admin	-1
Design	0
Production	+4
Packing	+2
Warehouse	-1
Marketing	-3

What is the **total** change in the number of employees compared to last year?

$6 - 5 = 1$

(*tick one box*)

A 1 fewer ☐

B 1 more ☑

C 11 fewer ☐

D 11 more ☐

(1 mark)

© The City and Guilds of London Institute 2019

Q14 A manager wants to give a pay rise to everyone who is paid less than the average salary. This table shows the annual salaries of the employees in the company.

Employee	Salary (in £ thousands)
AJ ✓	16
TM	23
WF	23
SW	22
MT ✓	15.5
RD ✓	18.5
JR ✓	20
LS	23
PB	36

15.5
16
18.5
20
$\boxed{22}$
23
23
23
36

Tick all of the employees who are paid less than the median salary.

(1 mark)

Q15

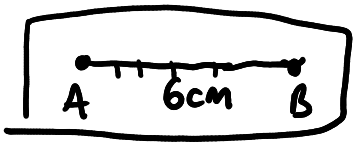

The distance between two villages on a map measures 6 centimetres.

The map has a scale 1:25 000

What is the actual distance between the two villages in **kilometres**?

$$\begin{array}{r} 325000 \\ \times \quad 6 \\ \hline 150000\text{cm} \end{array}$$

1500m => 1.5km

1.5 km

(1 mark)

End of Section 1.
When you have finished you MUST hand this booklet in to the invigilator before you pick up your calculator to start Section 2.

© The City and Guilds of London Institute 2019